Name: Date:

5.4 Equilateral and Isosceles Triangles

Find the value of x.

1.

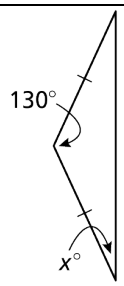

2.

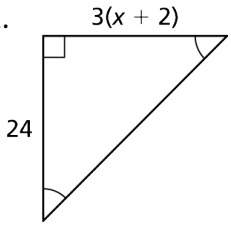

3.

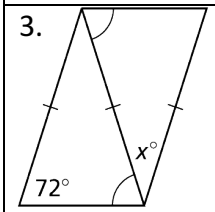

4.

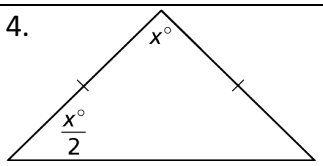

5.

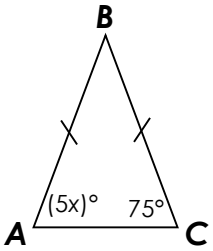

6.

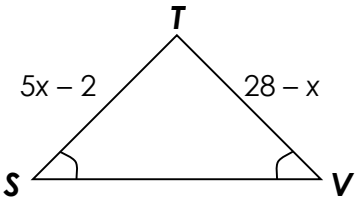

Name: Date:

7.

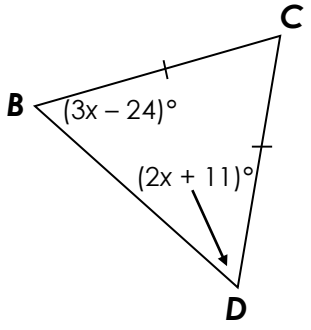

Find the values of x and y.

8.

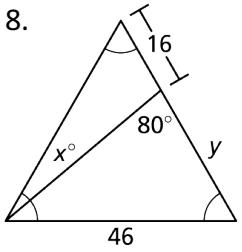

9.

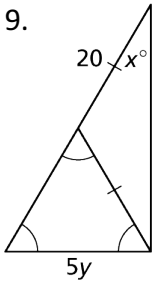

10.

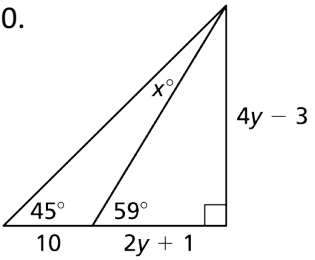

11.

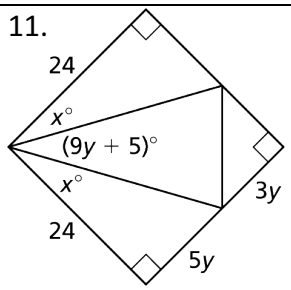